Compose 8 bars in Common Time

Compose 8 bars in Cut Time

Compose 8 bars in $\frac{6}{8}$ Time

Write the Seven Modes with C as the Root

Write the Seven Modes with Bb as the Root

Write the Seven Modes with D as the Root